1ねんせい

さくらんぼけいさん ひきざん ステップ２（5）

ねん　　くみ　なまえ

(1) 12-7=

10

(2) 15-9=

10

(3) 11-6=

10

(4) 18-9=

10

(5) 11-2=

10

(6) 16-9=

10

(7) 14-5=

10

(8) 13-7=

10

(9) 11-5=

10

(10) 14-9=

10

(11) 13-5=

10

(12) 17-9=

10

(13) 12-8=

10

(14) 11-8=

10

(15) 16-8=

10

(16) 12-9=

10

幼児・小学生・中学生向けの無料学習プリントサイト 学習プリント.com

このプリントはウェブサイトで無料ダウンロードできます　http:// 学習プリント .com